Systems of Inequality

Graph each system

Ex1)

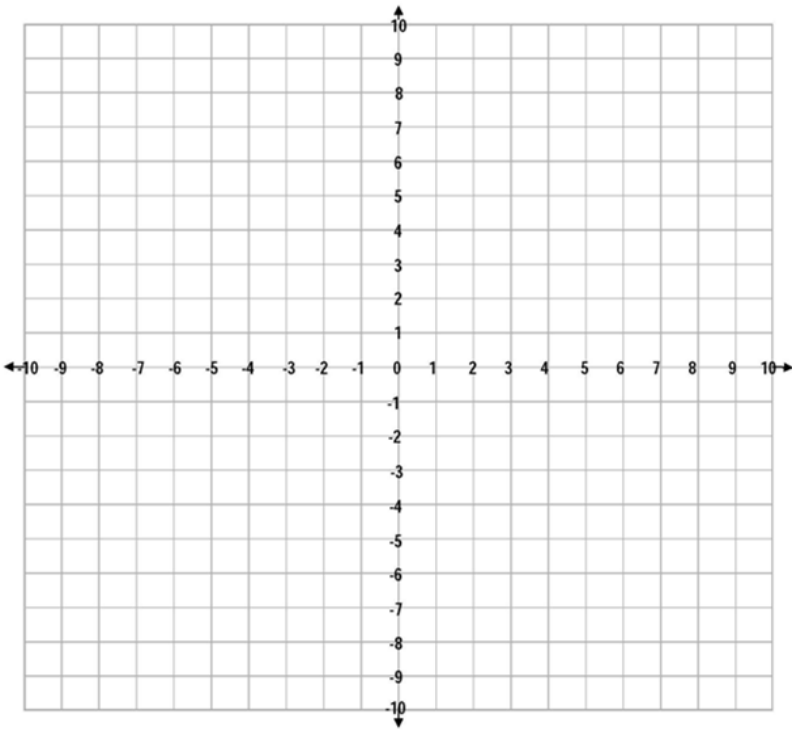

$y < x - 4 \; and \;\; y \geq -x + 3$

Ex2)

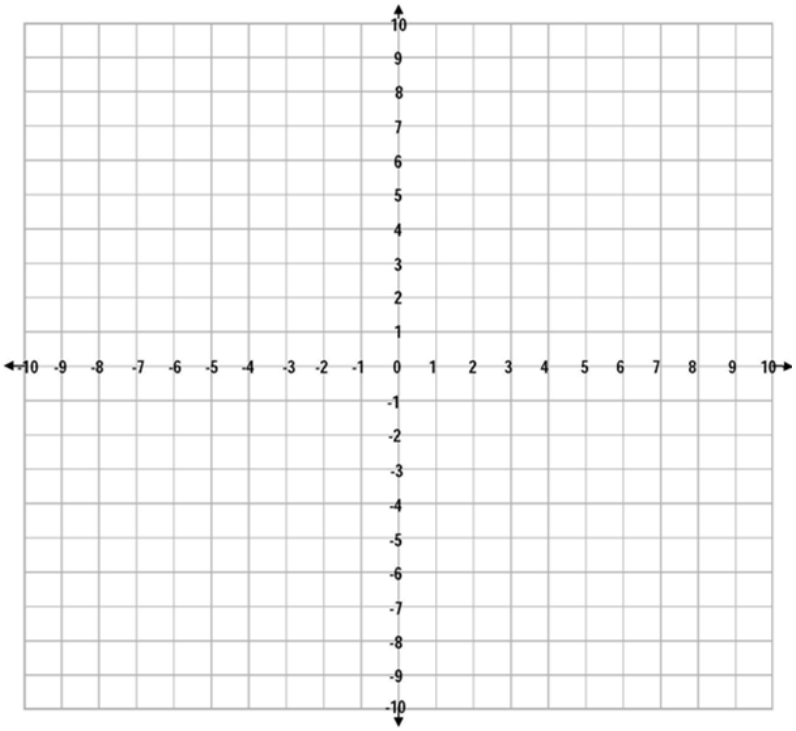

$y \geq -x - 2 \; and \; y < 4$

Ex3)

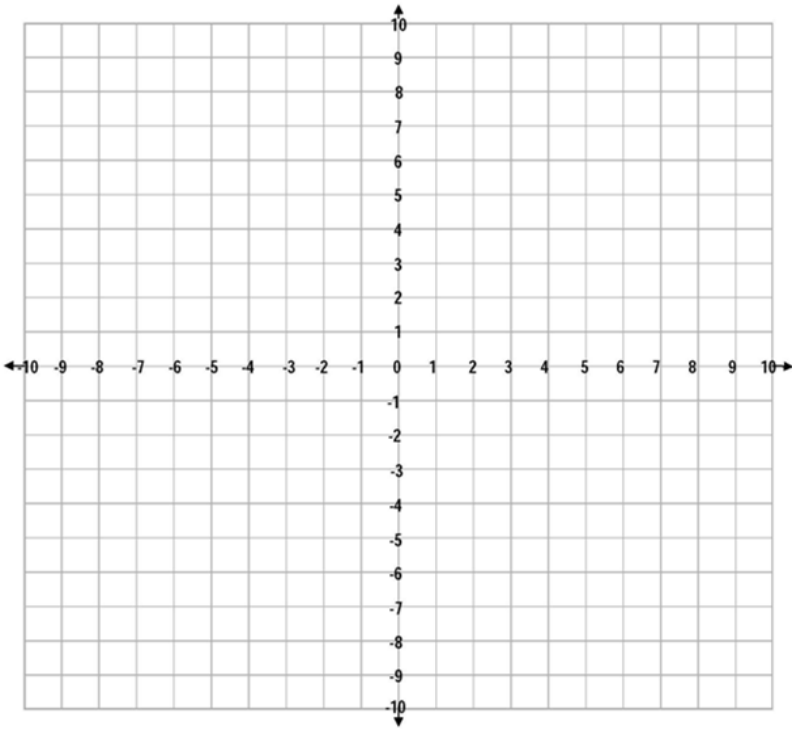

$2x + 3y \geq \quad 6$

$4x - 3y < -6$